Leaps and bounds

Question Bank

LKG

Rainbow Publishers Pvt. Ltd.
IX/14-15, Kakkanad-Pallikkara Road, Athani, Kusumagiri.P.O., Kakkanad, Kochi-682 030
Phone : 0484-2429261, 3291869, 8594040422
E-mail: rainbowpublishers@ymail.com
Website:rainbowpublishersindia.com

(Model Question Paper)

FIRST TERMINAL EXAMINATION

LKG

Total Marks Obtained out of 25

Leaps and bounds - English

(Oral Examination)

Time : 2 hrs
Max. Marks : 25

1. Look at the pictures. Name three things that start with the given letter: 6

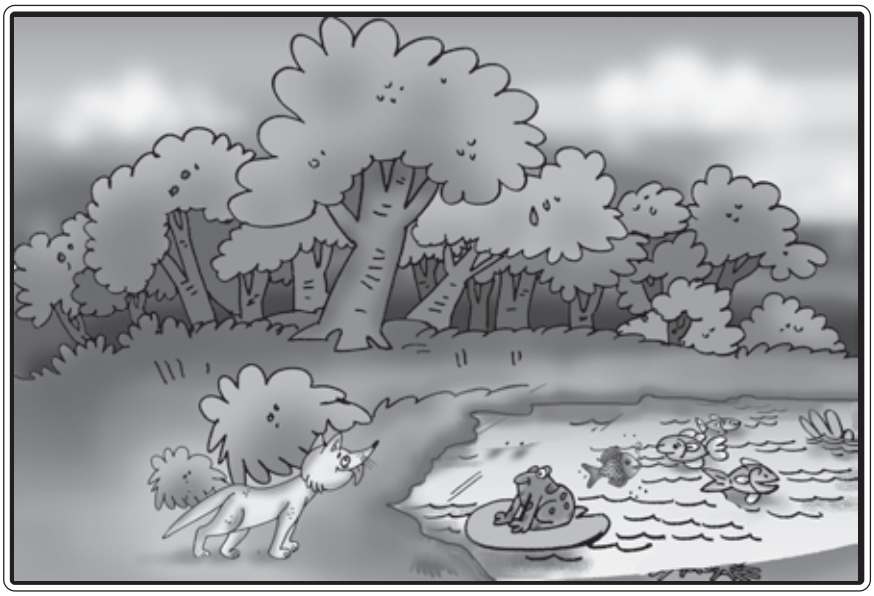

fuh

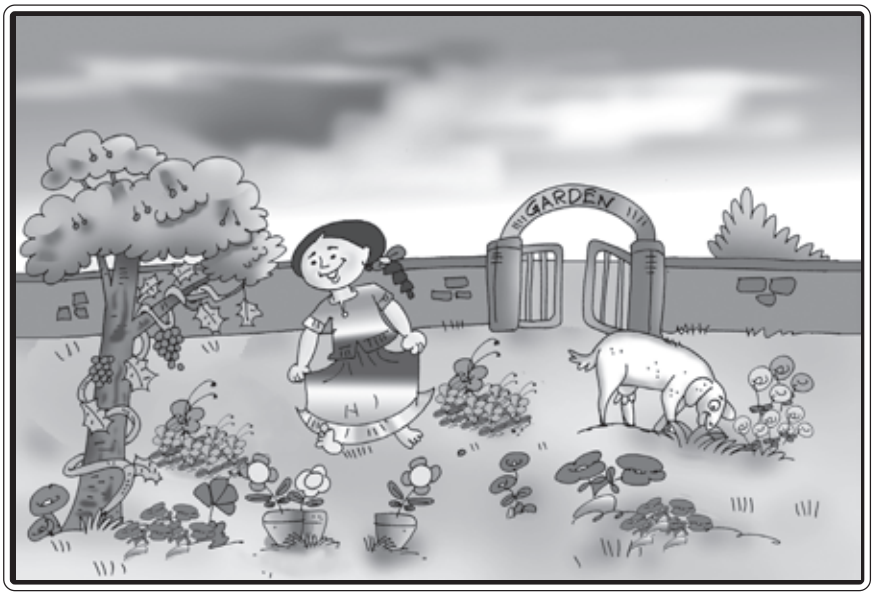

guh

2. Read these letters and say two words starting with these letters: 8

C E D A

3.

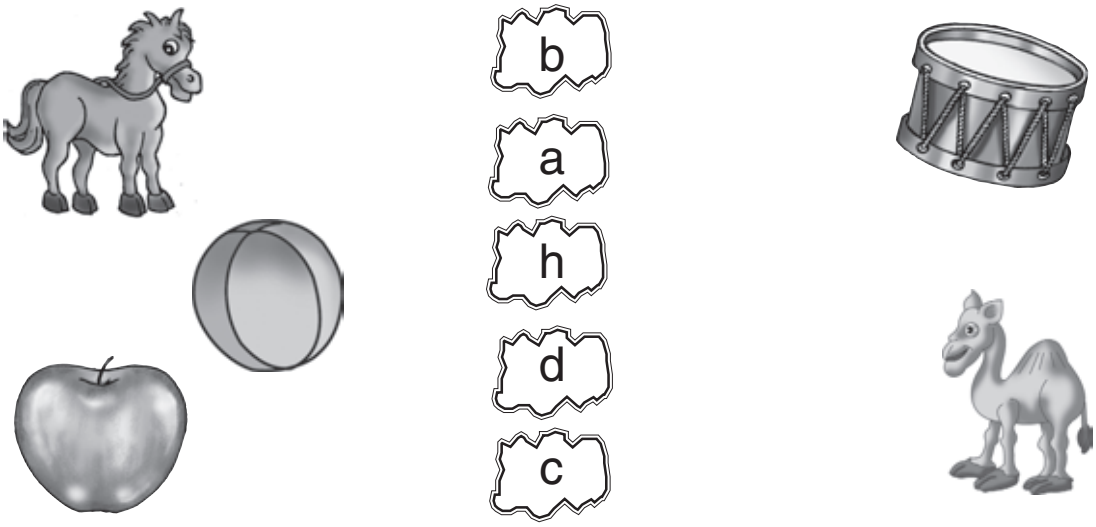

Match the letter to the correct picture: **5**

4. Recite any one of the 2 nursery rhymes given here: **3**

Two little hands go clap, clap, clap.

or

Teddy bear, teddy bear, turn around.

5.

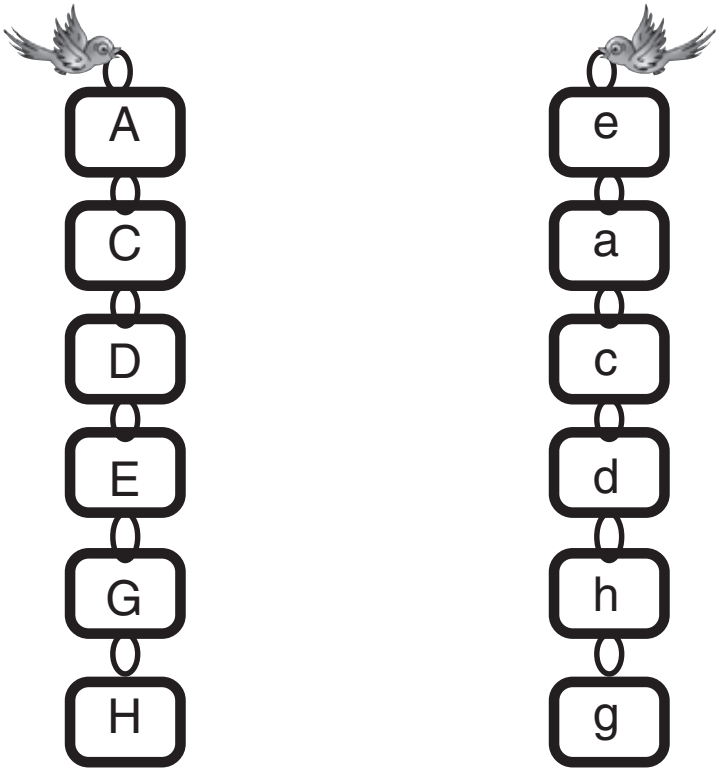

Match the capital letters to their small letters: **3**

(Model Question Paper)

FIRST TERMINAL EXAMINATION

LKG

Total Marks Obtained out of 25

Leaps and bounds - Arithmetic

Time : 2 hrs
Max. Marks : 25

(Oral Examination)

1.

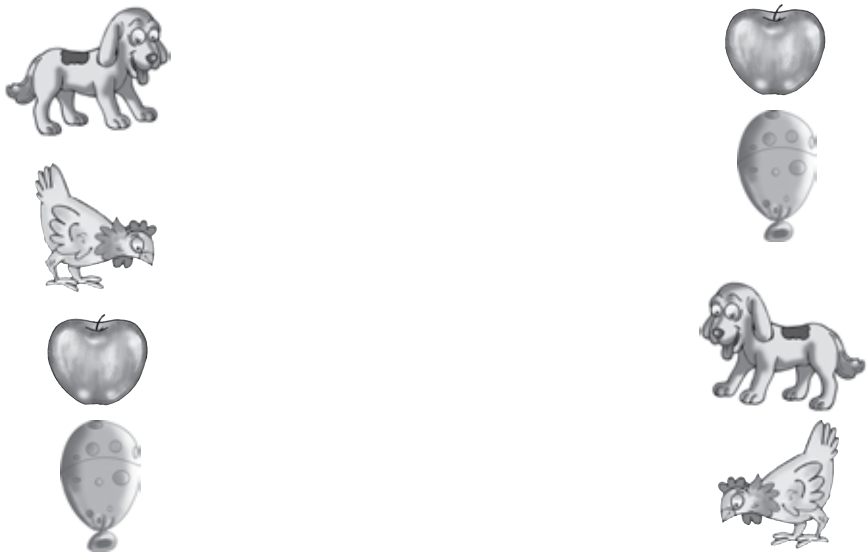

Join things of the same kind: **4**

2. What comes next? Select the correct one: **4**

a.

b.

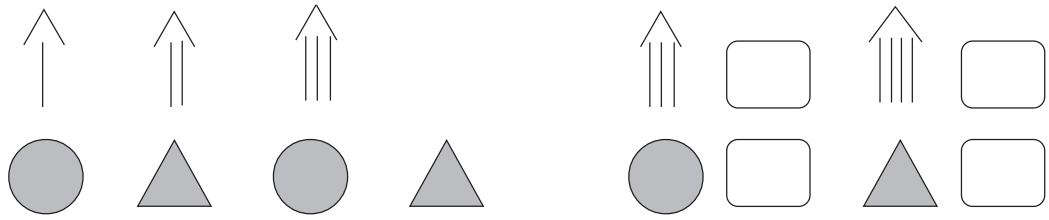

3.

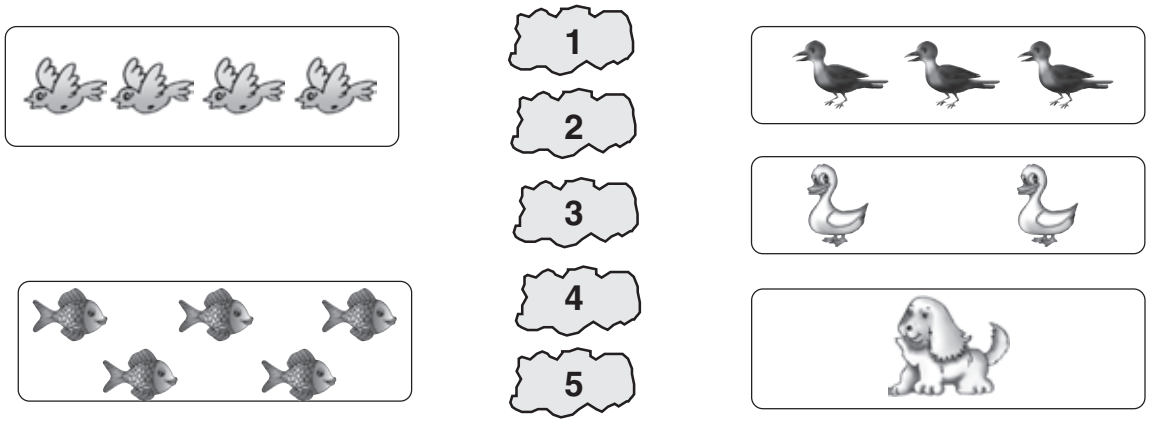

Match numbers: **5**

4. Cross the odd one: **4**

a.

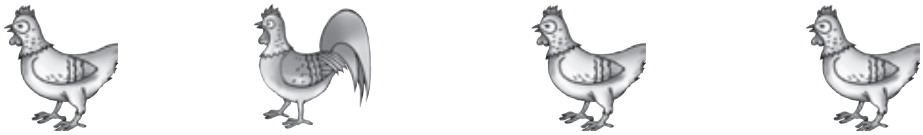

b.

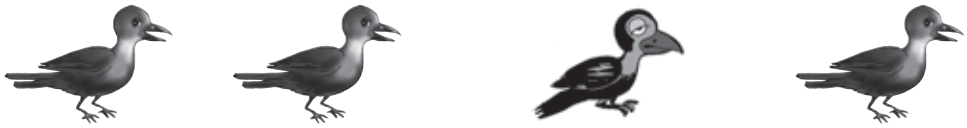

5. Answer these questions in one word: **2**

a. How many noses do you have? ☐

b. How many hands do you have? ☐

6.

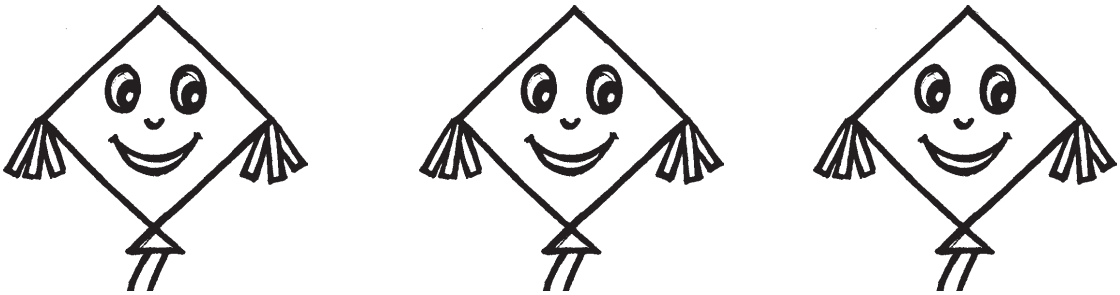

Colour one kite: **2**

7. Make a ring around the big object: **2**

a.

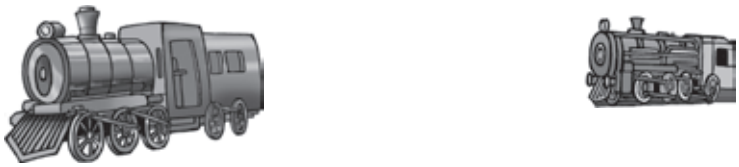

b.

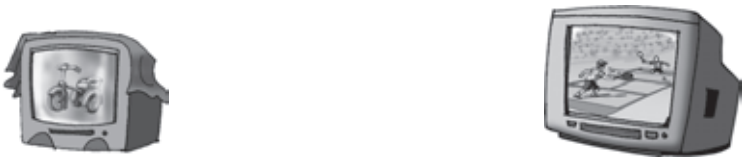

8. Read these numbers: **2**

2 4 5 7

(Model Question Paper)

FIRST TERMINAL EXAMINATION

LKG

Total Marks Obtained out of 25

Leaps and bounds - GK

Time : 2 hrs
Max. Marks : 25

(Oral Examination)

1.

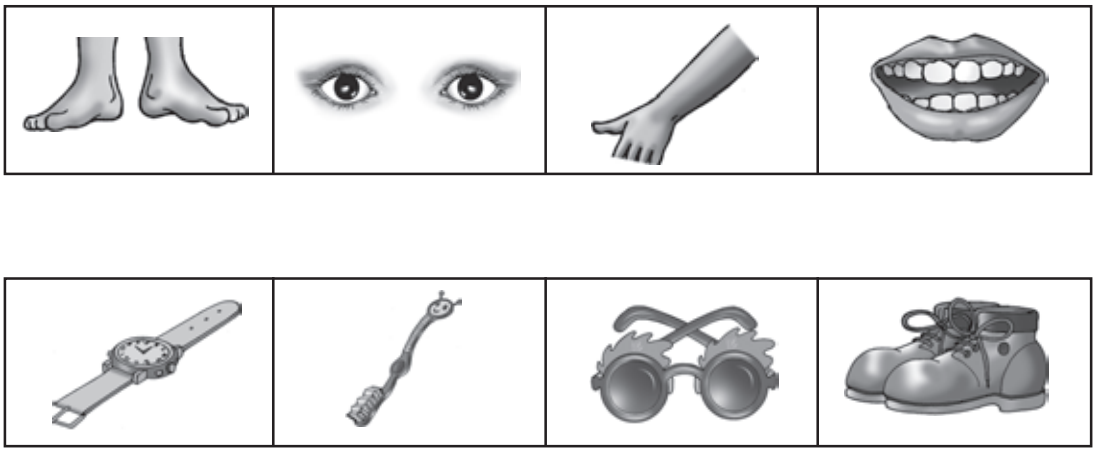

Match the pictures: **4**

2. What do they eat? Tick in the box: **6**

a.

b.

c.

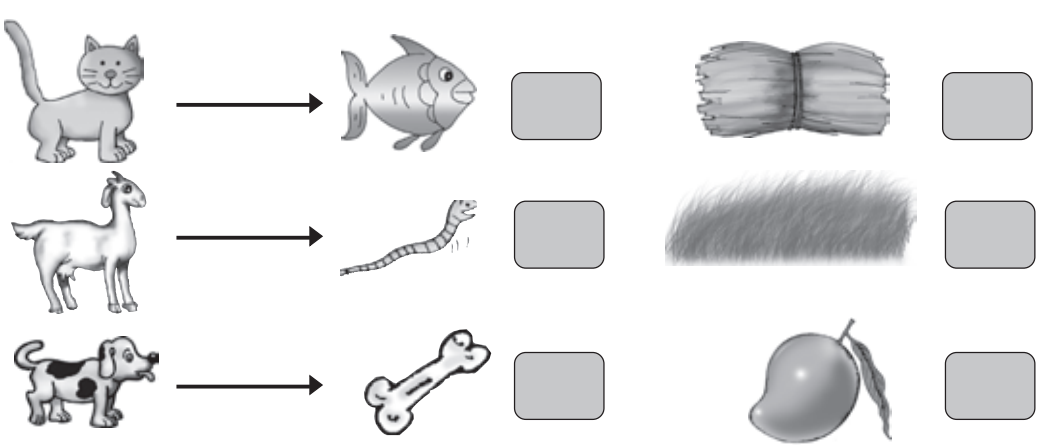

3. Tick the correct answer: **5**

a.	Which flower always turns to the Sun?	rose	sunflower	
b.	Which flower grows in water?	hibiscus	lotus	
c.	Which animal lives in water?	fish	lion	
d.	Which animal lives in land and water?	frog	fish	
e.	Which is a wild animal?	zebra	goat	

4.

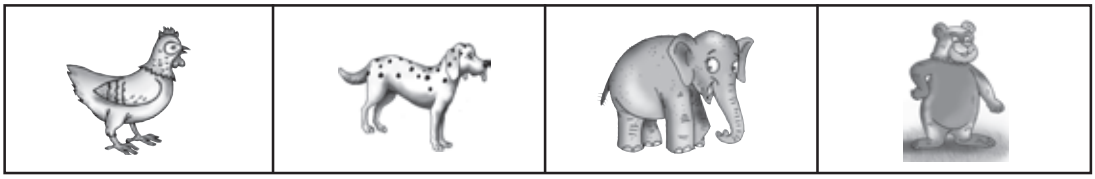

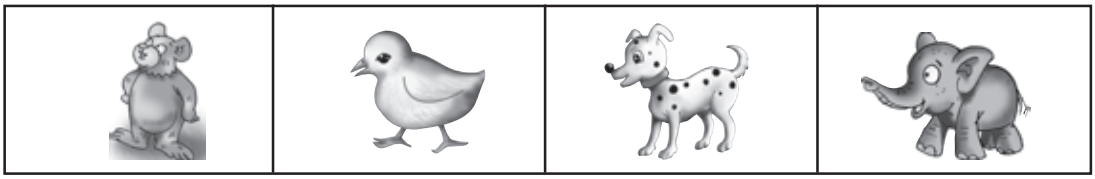

Match animal with its baby: **4**

5. Cross out the odd one: **3**

a.

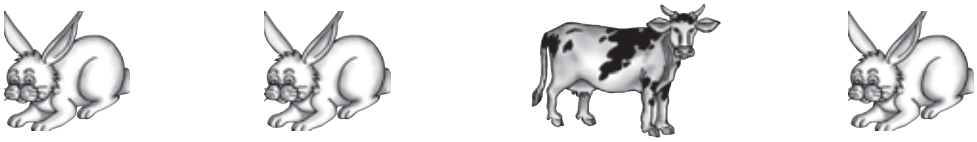

b.

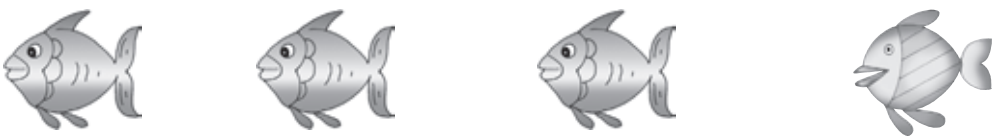

c.

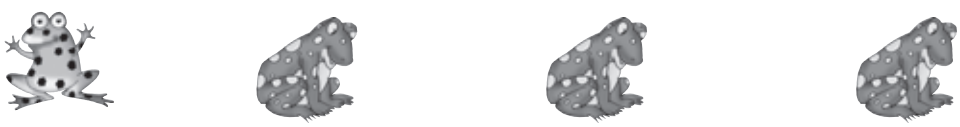

6.

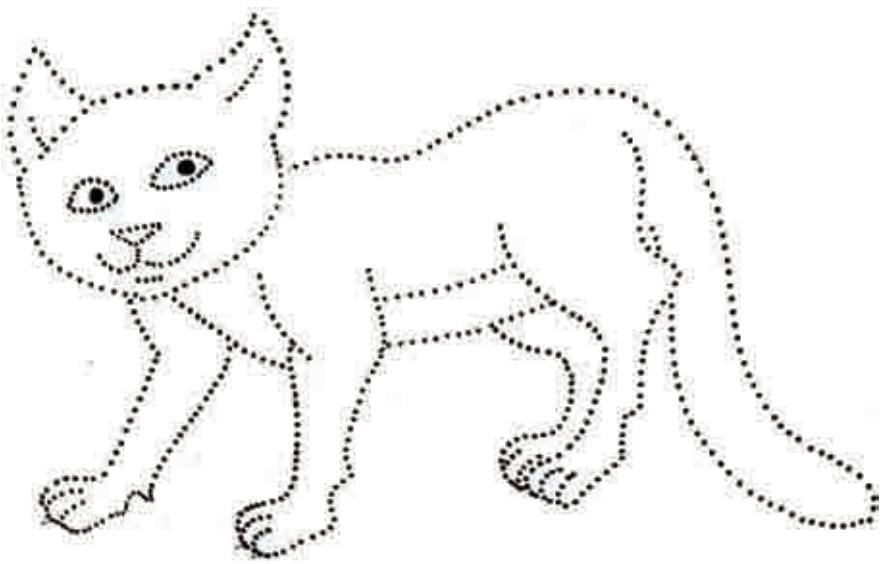

Join the dots and colour the animal: **3**

(Model Question Paper)

SECOND TERMINAL EXAMINATION

LKG

Total Marks Obtained out of 25

Leaps and bounds - English

Time : 2 hrs
Max. Marks : 25

(Oral Examination)

1. Look at the picture and say 3 words each starting with the given sound: 6

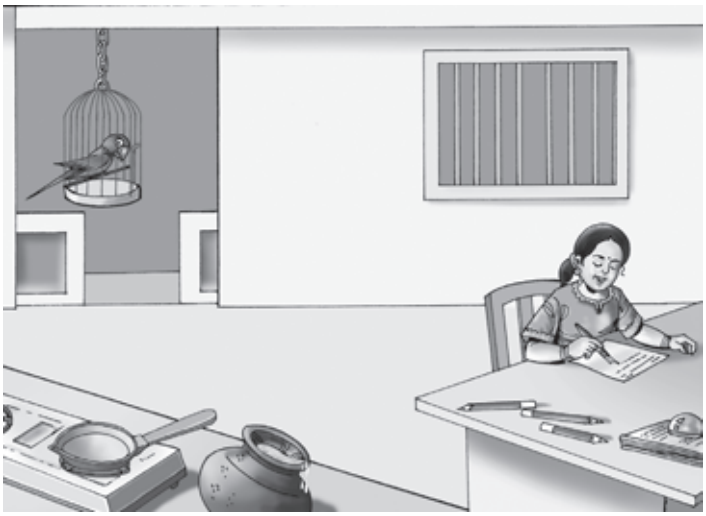

puh

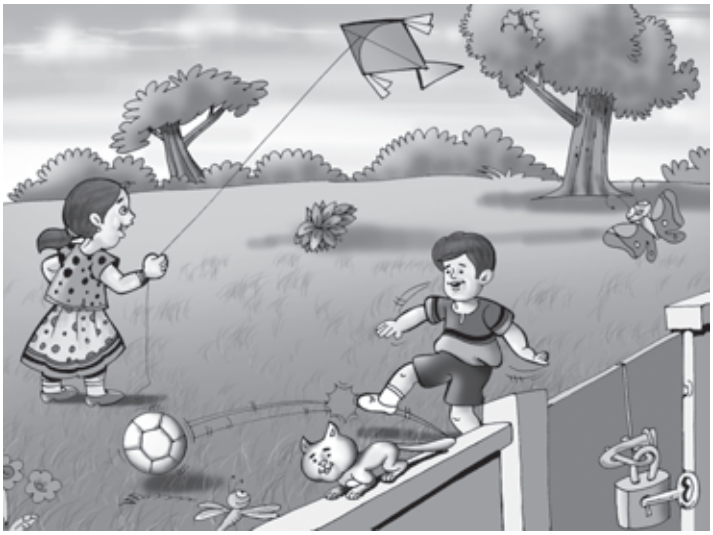

kuh

2.

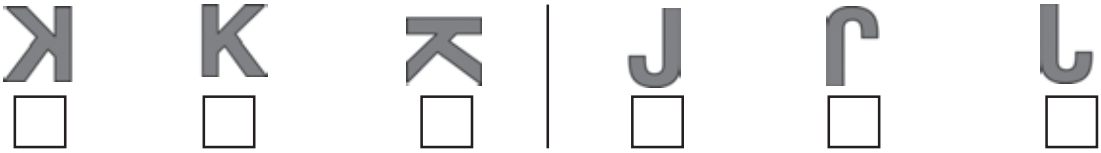

Which is the correct letter? Tick in the box: 2

3. Choose the correct object: **3**

M for .....

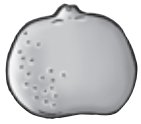
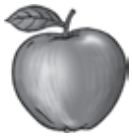
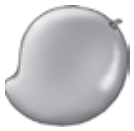

O for .....

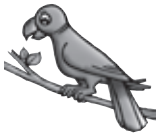
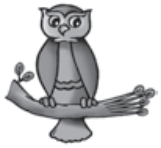
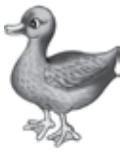

J for.....

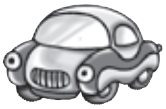
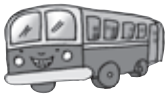
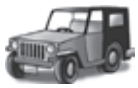

4. Say a word each starting with the following sounds: **3**

'huh' 'o' 'ih'

5. Match the following: **3**

N - q

Q - l

L - n

6. Name the first letter: **4**

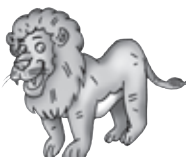
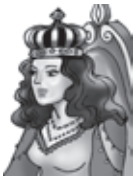
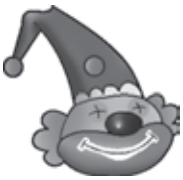
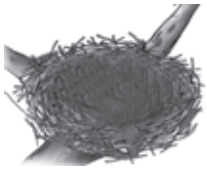

.....ion .....ueen .....oker .....est

7. Which story do you like the most ? **2**

8. Recite any nursery rhyme you know: **2**

(Model Question Paper)

SECOND TERMINAL EXAMINATION

LKG

Total Marks Obtained out of 25 ☐

Leaps and bounds - Arithmetic

Time : 2 hrs
Max. Marks : 25

(Oral Examination)

1. Count and say the number: **6**

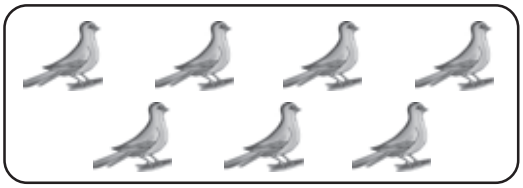

☐

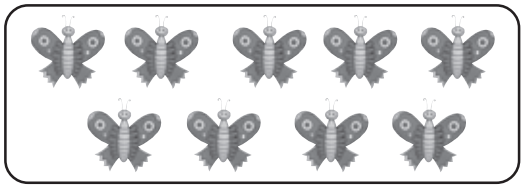

☐

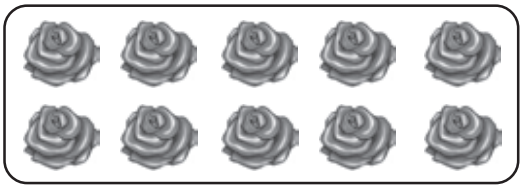

☐

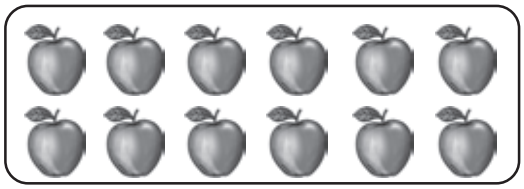

☐

2.

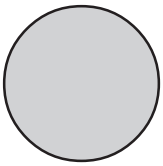

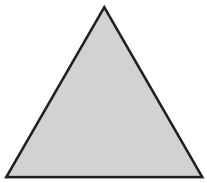

Name these shapes: **2**

3. What shape comes next? Tick the correct answer: **4**

a.

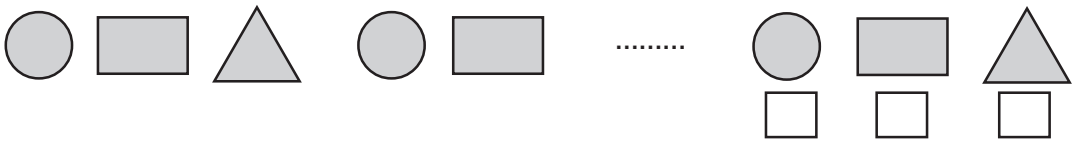

b.

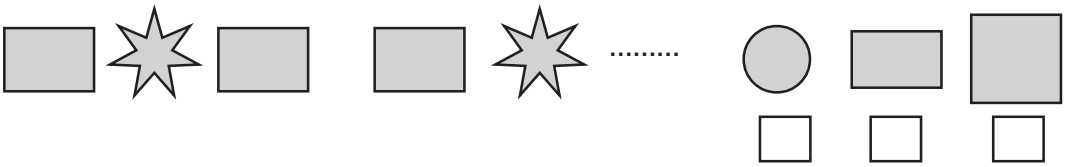

4. Say the missing numbers: **3**

7							14

5. Which has less numbers ? **2**

i. a.

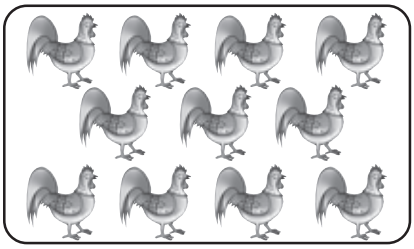

b.

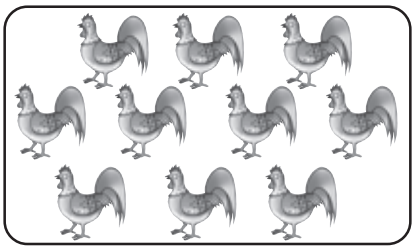

ii. a.

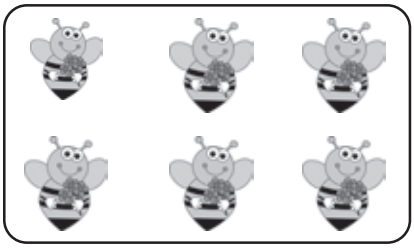

b.

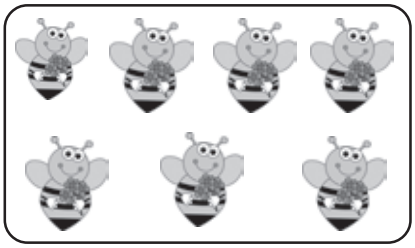

6. Count the numbers backward from 10 to 1: **5**

7.

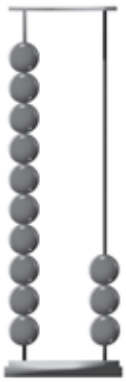

Count and say: **3**

1 ten and
3 ones make

= .....

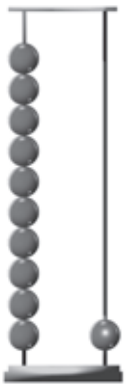

1 ten and
1 more make

= .....

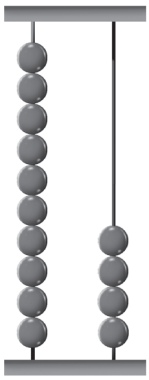

1 ten and
4 ones make

= .....

(Model Question Paper)

SECOND TERMINAL EXAMINATION

LKG

Total Marks Obtained out of 25 ☐

Leaps and bounds - GK

Time : 2 hrs
Max. Marks : 25

(Oral Examination)

1.

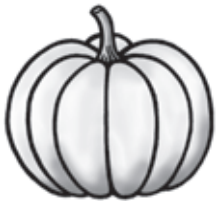

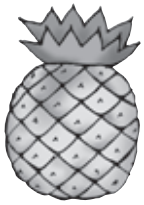

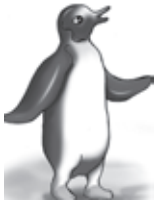

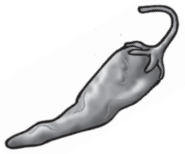

Name these pictures: **6**

2. Match A to B: **4**

A.

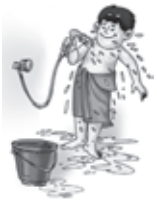
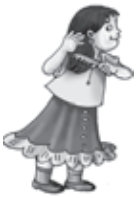
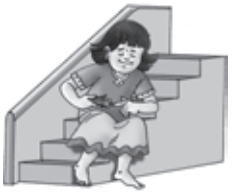
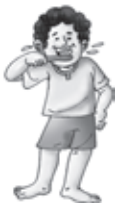

B.

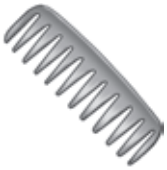
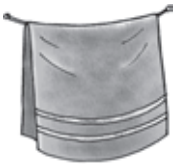
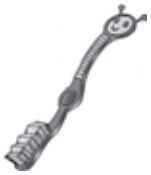
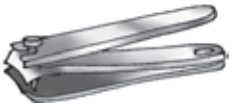

3. Which is good? Which is bad? Tick all good things: **6**

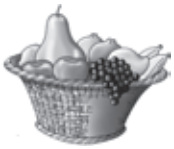 ☐
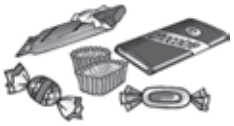 ☐
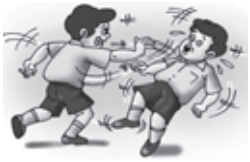 ☐

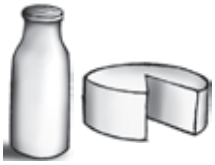 ☐
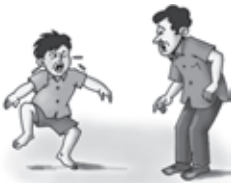 ☐
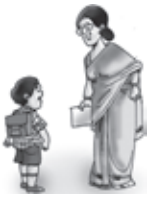 ☐
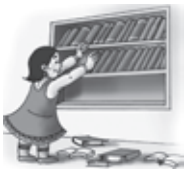 ☐

4. Tick in the box for the correct picture: **4**

a. A bird that gives us eggs.

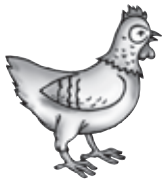 ☐ 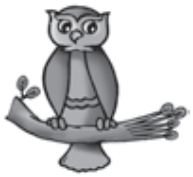 ☐ 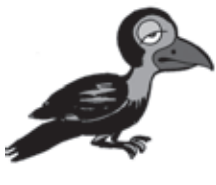 ☐

b. A fruit which we peel and eat.

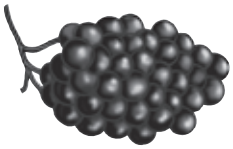 ☐ 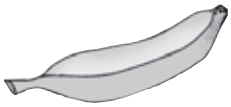 ☐ 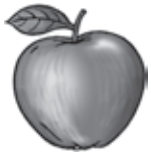 ☐

c. A bird that can swim.

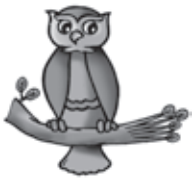 ☐ 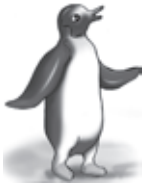 ☐ 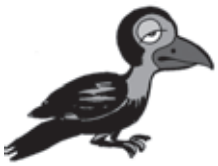 ☐

d. A vegetable that is bitter.

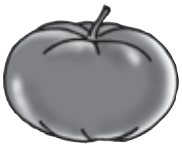 ☐ 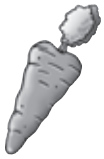 ☐ 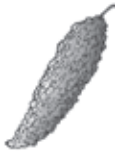 ☐

5. Answer the following:

a) Say the 2 magic words. **2**

b) Name the festival of light. **1**

c) For which festival does Santa Claus bring presents? **1**

d) Name the bird that cannot fly. **1**

(Model Question Paper)

ANNUAL EXAMINATION

LKG

Total Marks Obtained out of 25

Leaps and bounds - English

Time : 2 hrs
Max. Marks : 25

(Oral Examination)

1. Say 4 words each starting with the given sound: **8**

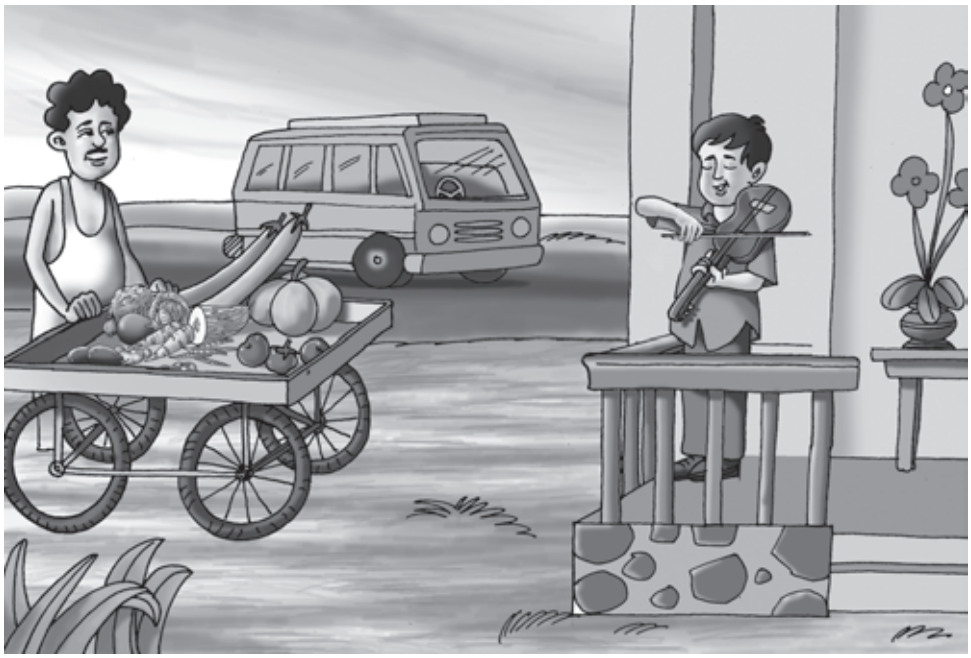

'vuh'

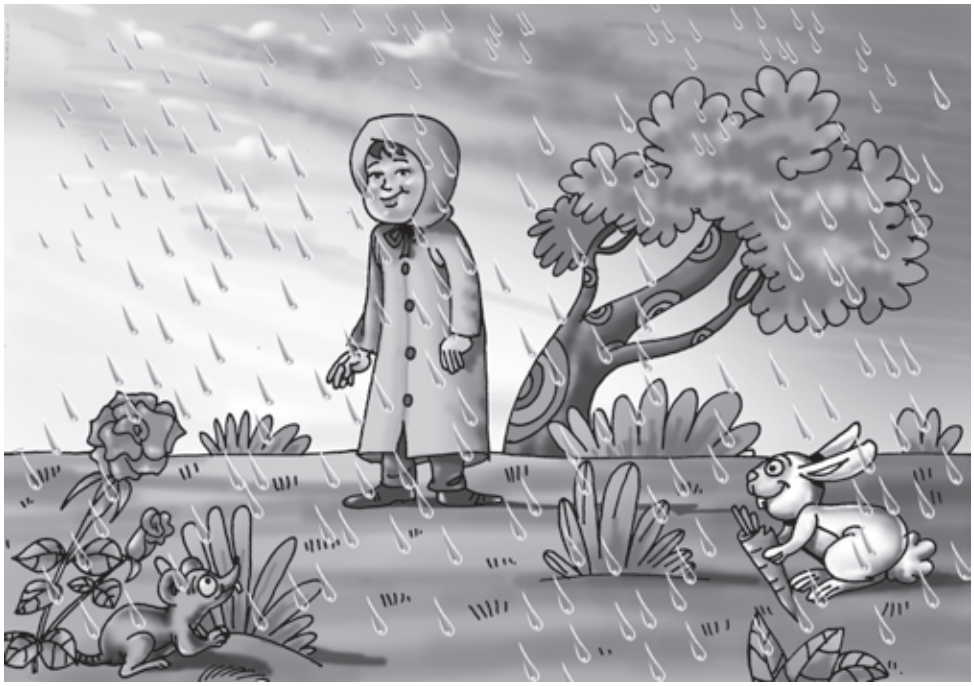

'ruh'

2. Name the following: **3**

a. An animal with the sound "yuh".

b. A flower with the sound "sss".

c. A part of the house starting with "wuh".

3. Circle 2 pictures for each sound: **4**

W -

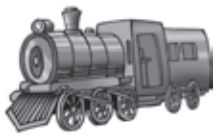
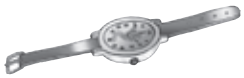
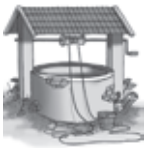
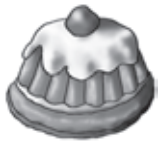

Y -

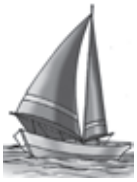
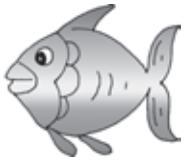
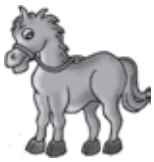
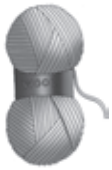

4. Say any 1 word with the given sound: **3**

'tuh' 'yuh' 'ks'

5.

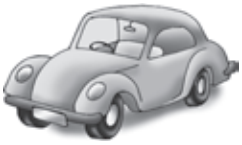

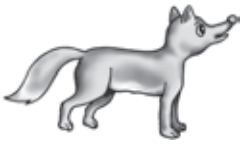

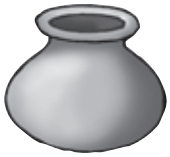

Look at each picture and say the missing letter: **4**

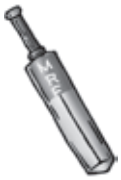

c ..... r f ..... x p ..... t b ..... t

6. Read these words: **3**

mat rat box

(Model Question Paper)

ANNUAL EXAMINATION

LKG

Total Marks Obtained out of 25 ☐

Leaps and bounds - Arithmetic

Time : 2 hrs
Max. Marks : 25

(Oral Examination)

1. Say the missing numbers: **3**

21	22		24	25		27		29	30
31		33		35			38	39	
	42	43			46	47		49	50

2. Count and say the number. Which is more? **4**

a.

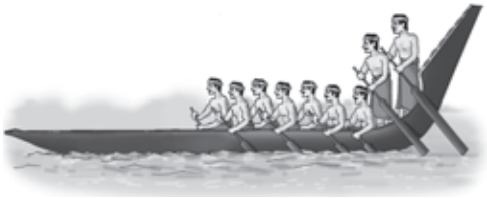

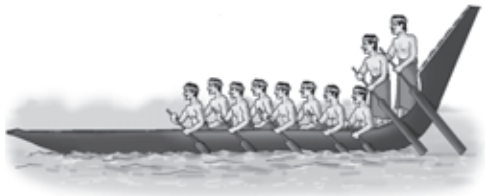

☐ ☐

b.

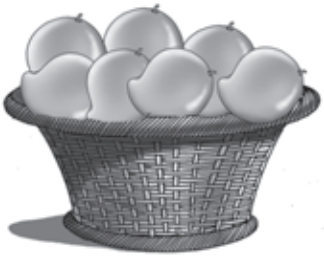

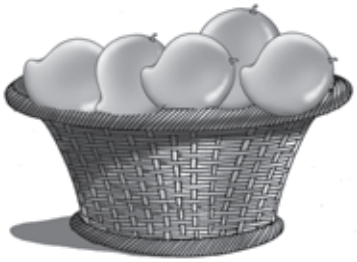

☐ ☐

3. Read these numbers: **3**

17 15 19

4. Say the numbers from 1 to 20: **5**

5. How many - 4

a.

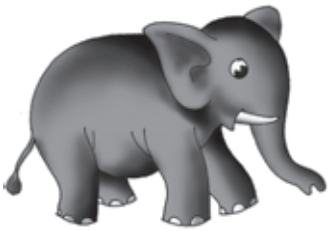

legs does an elephant have?

b.

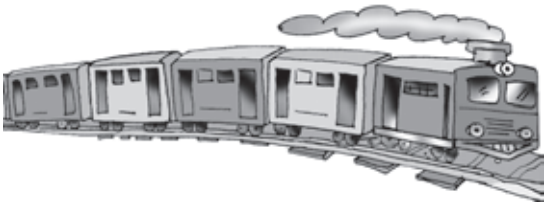

bogies does this train have?

c.

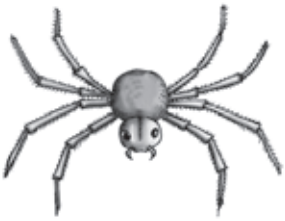

legs does spider have?

d.

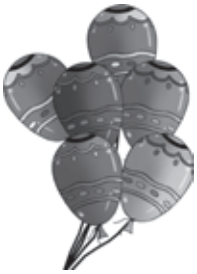

balloons in this bunch?

6.

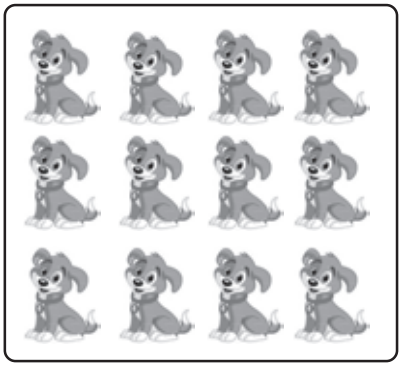

Count and match to number: 6

10

8

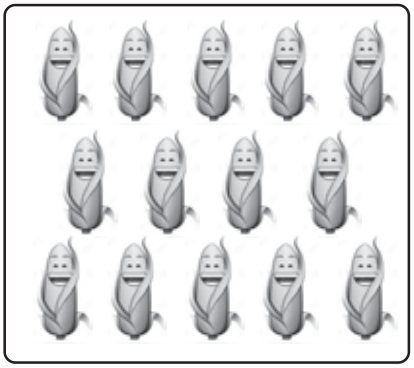

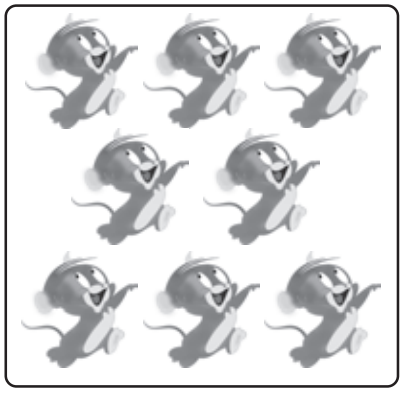

12

14

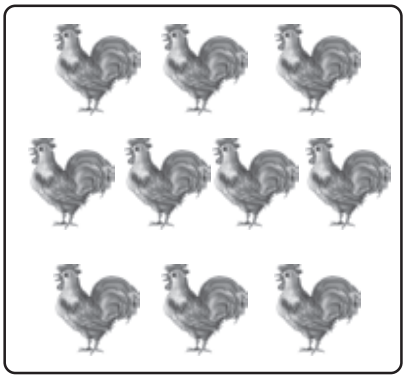

(Model Question Paper)

ANNUAL EXAMINATION

LKG

Total Marks Obtained out of 25

Leaps and bounds - GK

Time : 2 hrs
Max. Marks : 25

(Oral Examination)

1.

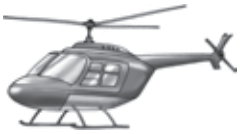

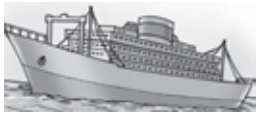

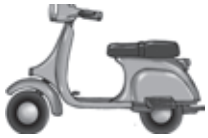

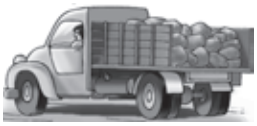

Name each vehicle. Also say whether it travels by land, air or sea: **6**

2.

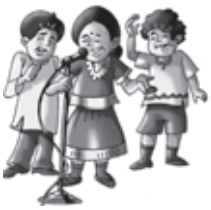

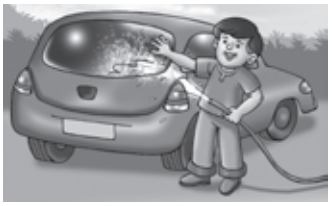

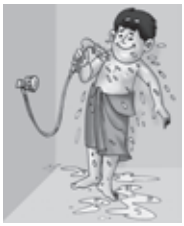

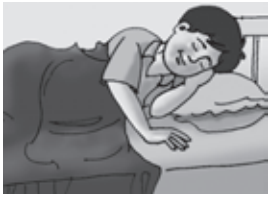

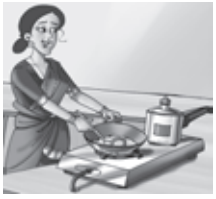

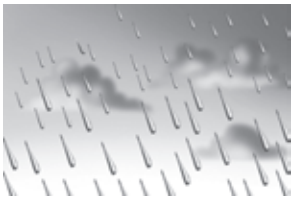

Teacher can read each word. The child has to identify the picture: **6**

{rain bathing cooking singing sleeping washing car}

3. Look at each picture and answer the questions: **3**

a.

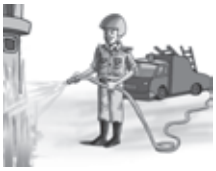

What is the fireman doing?

b.

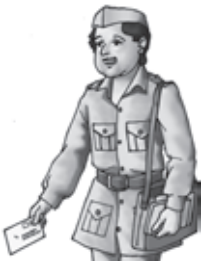

What is the postman holding in his hand?

c.

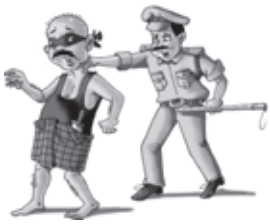

Who is catching the thief?

4. Tick the correct picture: **5**

a. We use this in winter.

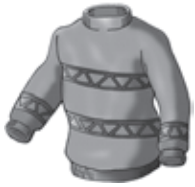 ☐ 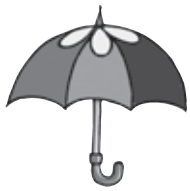 ☐

b. This vehicle does not need fuel.

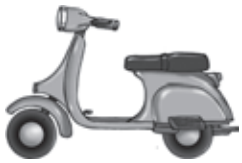 ☐ 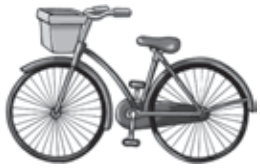 ☐

c. Used by a barber.

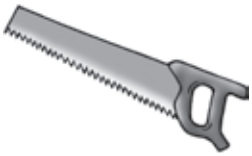 ☐ 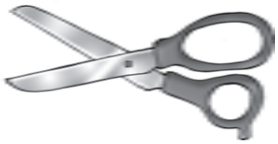 ☐

d. Used by a doctor.

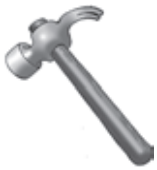 ☐ 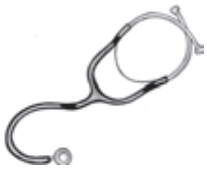 ☐

e. Which of these travels faster?

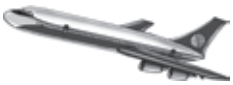 ☐ 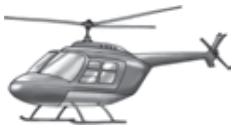 ☐

5. Answer the following: **5**

a. From where do we get water? (any one source)

b. Name two uses of water.

c. In which room do we sleep?

d. Name a vehicle that has three wheels.