Our Little World

Question Bank

LKG

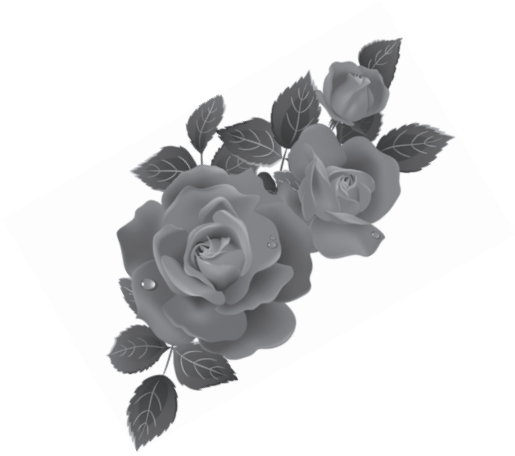

RAINBOW
PUBLISHERS PVT. LTD.
Value Education

IX/14-15, Kakkanad-Pallikkara Road, Athani
Kusumagiri P.O., Kakkanad, Kochi-682 030.
Phone: 0484-2429261, 9072391869, 8594040422

(Model Question Paper)

FIRST TERMINAL EXAMINATION
LKG

Time : 2 hrs
Max. Marks : 25

Total Marks Obtained out of 25

Our Little World - English

(Oral Examination)

1.

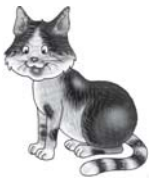

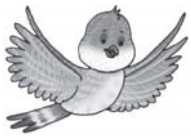

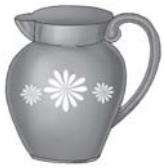

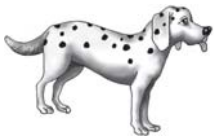

Name each picture: **4**

2. Read these letters: **5**

B D A H J

3. Match capital to small letter: **4**

E	g
F	e
G	i
I	f

The question papers will be printed in colour.

4. **Recite a nursery rhyme:** **4**

5. **Say the letters of the alphabet from A - J** **4**

6.

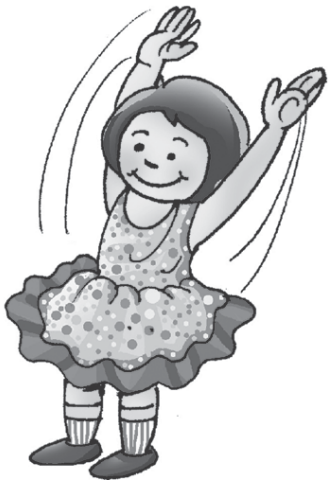

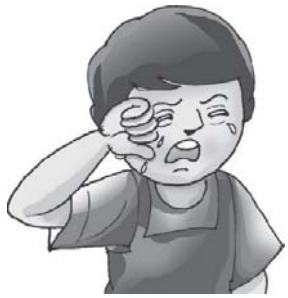

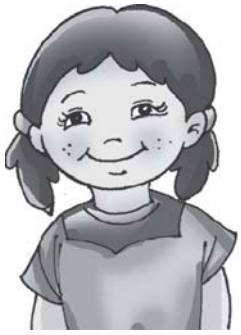

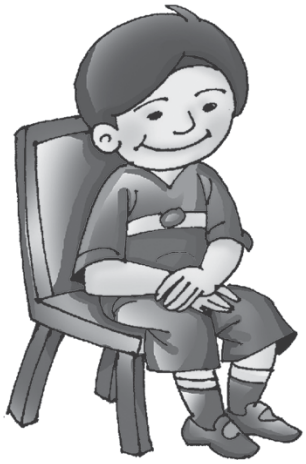

Each child to point out the picture as teacher reads the word one by one: **4**

Sit down | Hands up | Cry | Smile

(Model Question Paper)

FIRST TERMINAL EXAMINATION
LKG

Time : 2 hrs
Max. Marks : 25

Total Marks Obtained out of 25 ☐

Our Little World - Mathematics

(Oral Examination)

1.

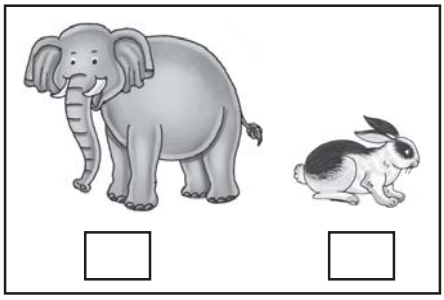

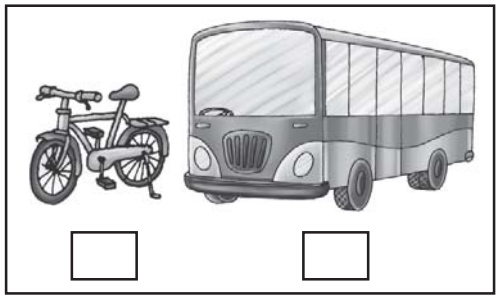

Which is big in each set? **4**

2.

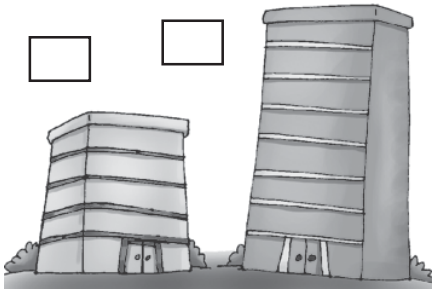

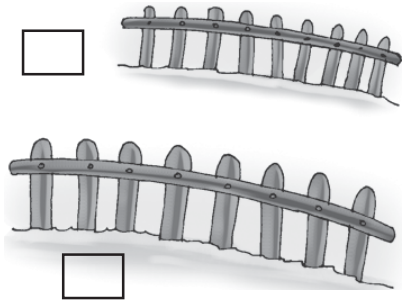

(a) Which one is short? **(b) Which is long?** **4**

3.

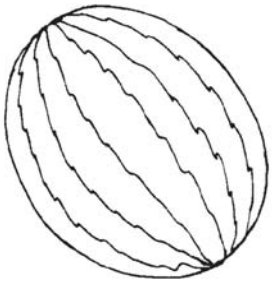

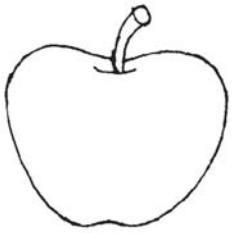

Colour the heavy fruit: **4**

4.

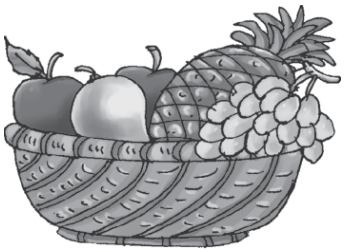

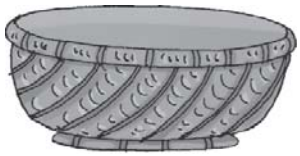

Tick the basket that has zero fruit: **2**

5. **Say the numbers from 1-10:** **5**

6.

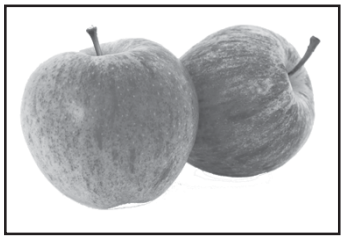

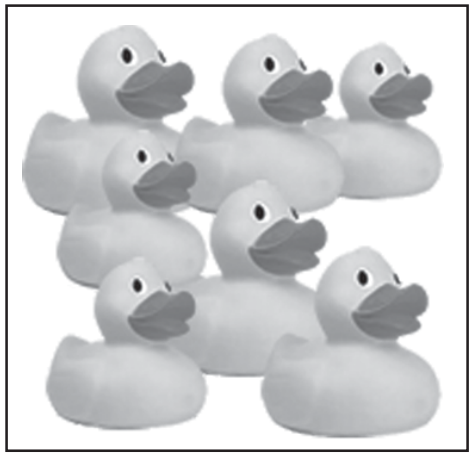

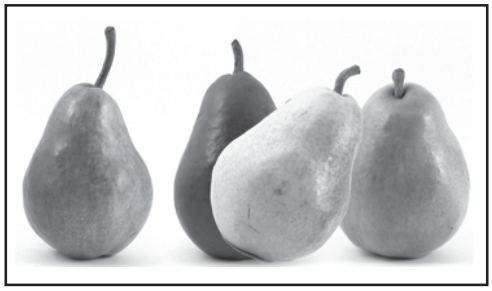

Count and say the number: **6**

(Model Question Paper)

FIRST TERMINAL EXAMINATION
LKG

Time : 2 hrs
Max. Marks : 25

Total Marks Obtained out of 25 ☐

Our Little World - EVS

(Oral Examination)

1.

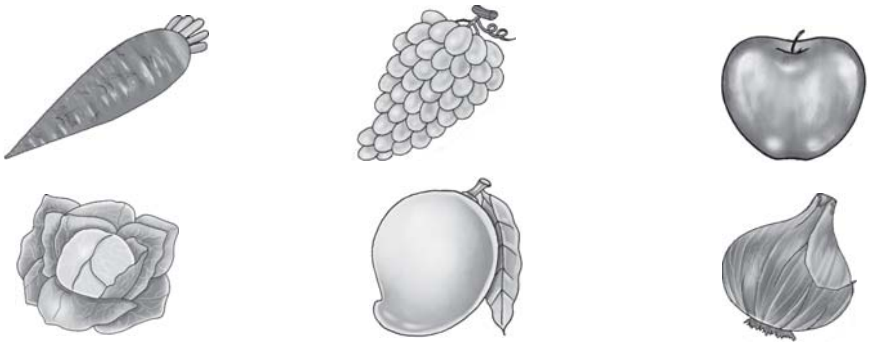

Name these fruits and vegetables: **6**

2.

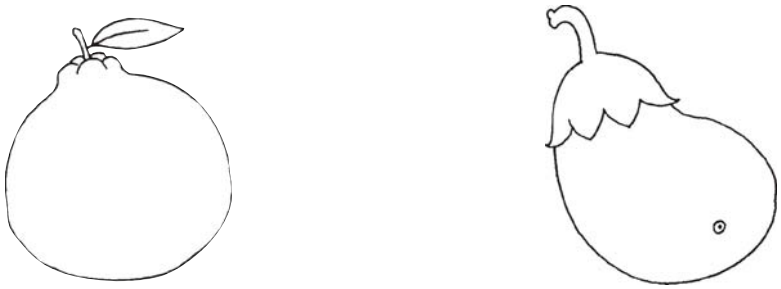

Colour and tick the correct name: **4**

orange ☐ watermelon ☐ pumpkin ☐ brinjal ☐

3.

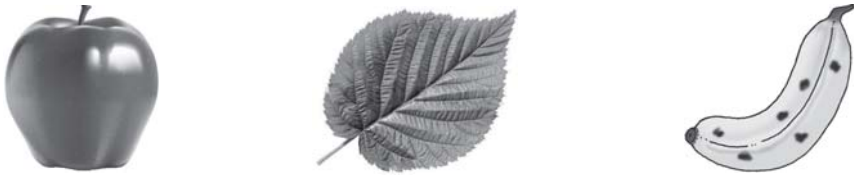

What is the colour? **3**

red ☐ black ☐ yellow ☐

blue ☐ green ☐ brown ☐

4.

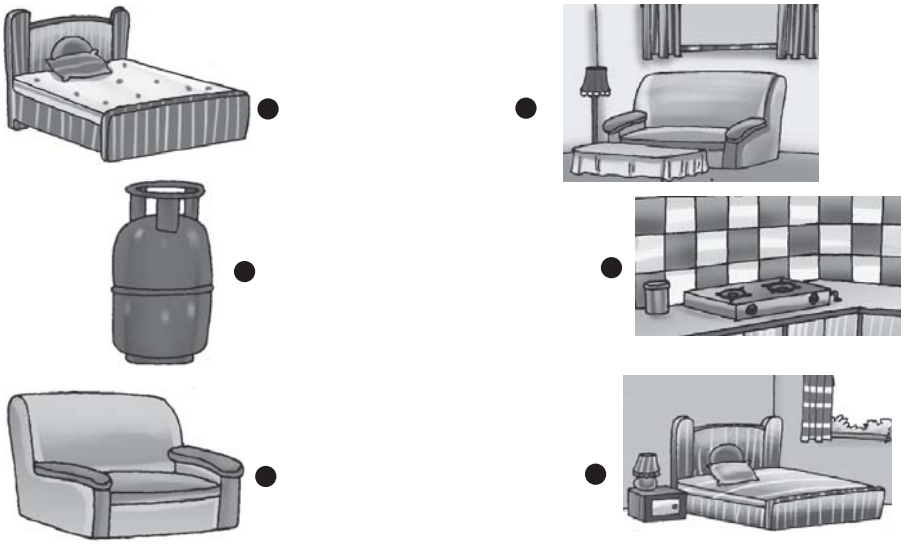

Match the things to the room where you can see them: **3**

5.

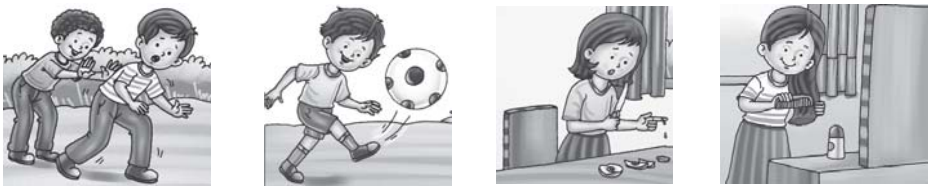

Cross out the wrong pictures. Tick the right ones: **4**

6.

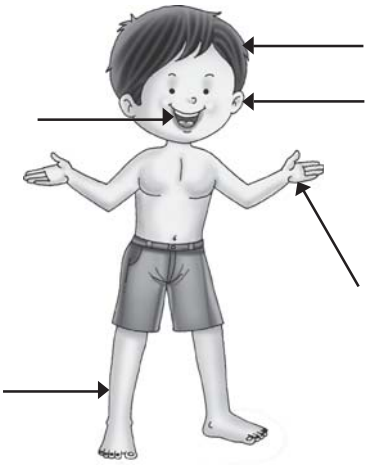

Name the body parts marked: **5**

(Model Question Paper)

SECOND TERMINAL EXAMINATION
LKG

Total Marks Obtained out of 25 [ ]

Our Little World - English

(Oral Examination)

Time : 2 hrs
Max. Marks : 25

1. Say the letters of the alphabet from A to T: **3**

2. Match capital to small letter: **3**

D	k
J	d
K	j
Q	r
R	t
T	q

3.

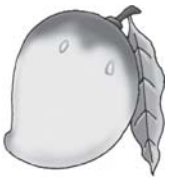

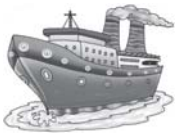

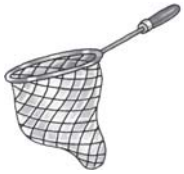

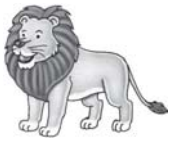

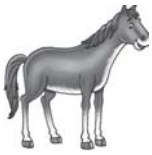

Match picture to the beginning letter: **5**

N

S

H

L

M

4.

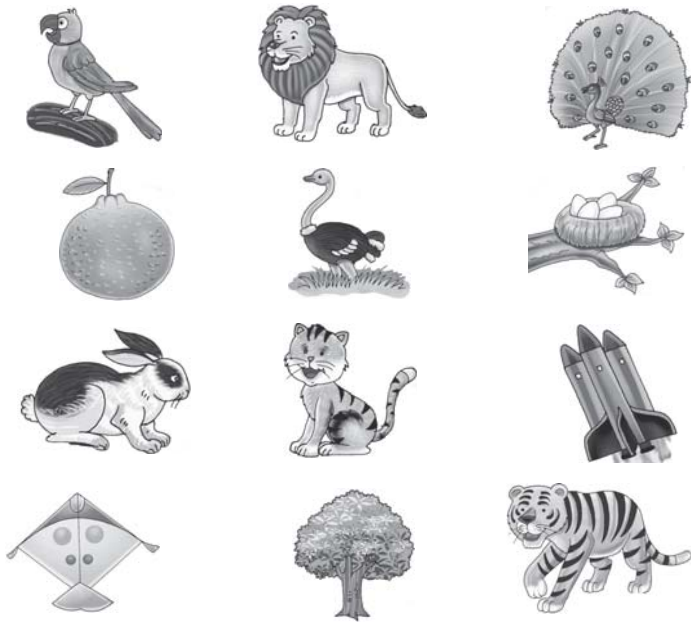

Put a cross (x) on the picture that does not start with the given letter: **8**

P →

O →

R →

T →

5. **Recite a nursery rhyme you have learnt:** **4**

6.

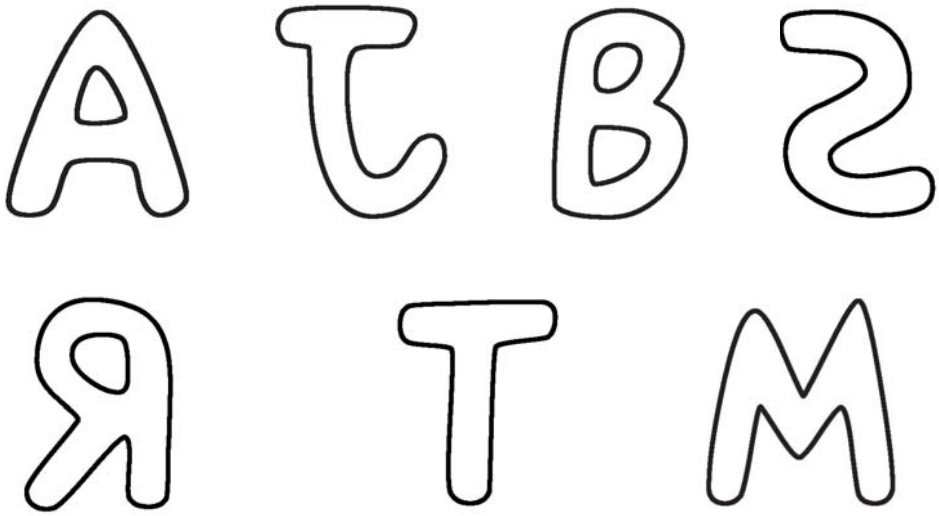

Colour only the letters that are correct: **2**

(Model Question Paper)

SECOND TERMINAL EXAMINATION

LKG

Time : 2 hrs
Max. Marks : 25

Total Marks Obtained out of 25

Our Little World - Mathematics

(Oral Examination)

1. Tick in the box: **4**

(a)

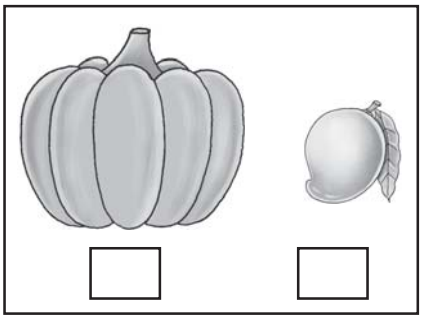

One that is heavy.

(b)

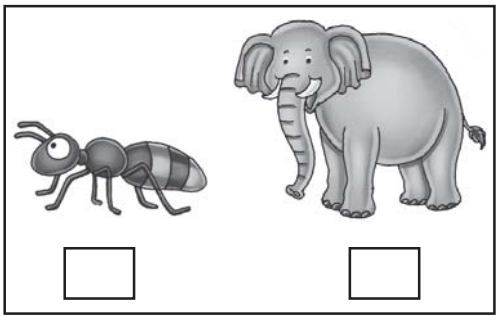

One that is small.

(c)

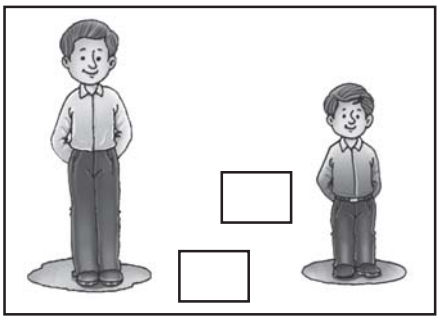

The short one.

(d)

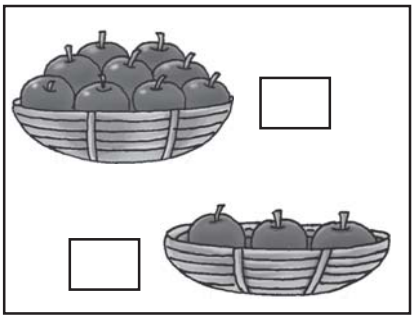

One that is more.

2. Tick the pup that is near the dog: **1**

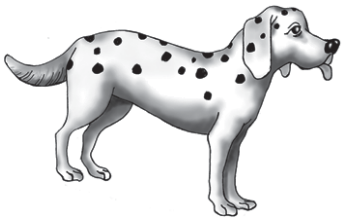

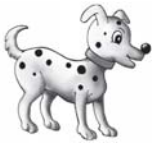

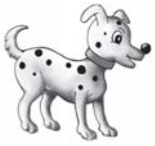

3. **Say the numbers from 1-20:** 4

4. **Read these numbers:** 4

12 15 18 20

5.

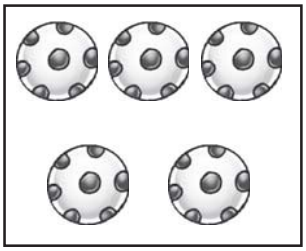

Count and circle the number: 4

5

6

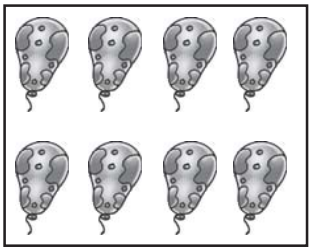

8

9

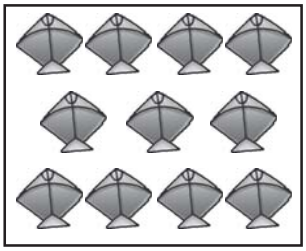

10

11

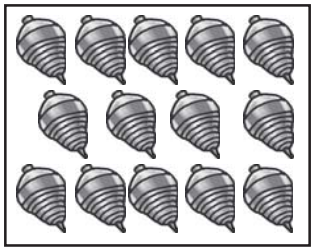

13

14

6.

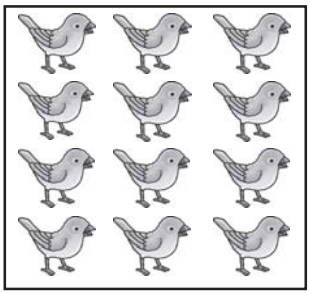

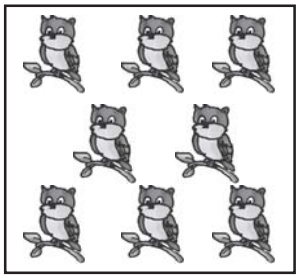

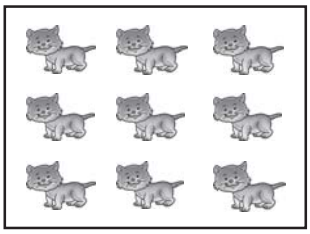

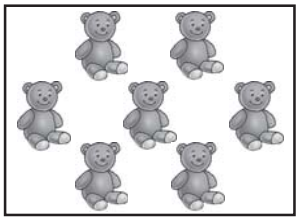

Count and match to number: 8

7

12

9

8

(Model Question Paper)

SECOND TERMINAL EXAMINATION
LKG

Total Marks Obtained out of 25 [ ]

Our Little World - EVS

(Oral Examination)

Time : 2 hrs
Max. Marks : 25

1.

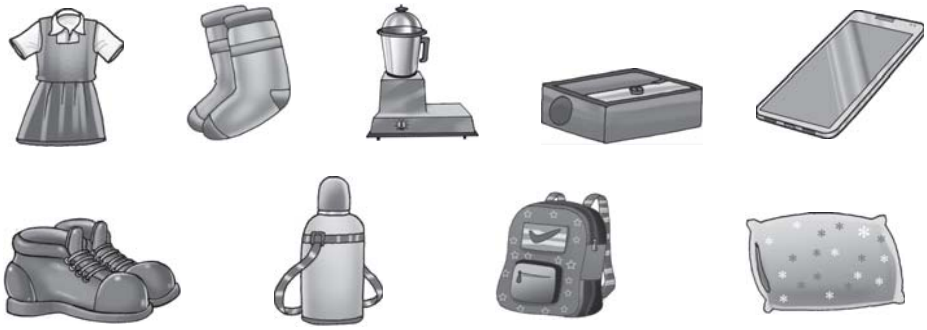

Circle the things you wear or take to school: **6**

2.

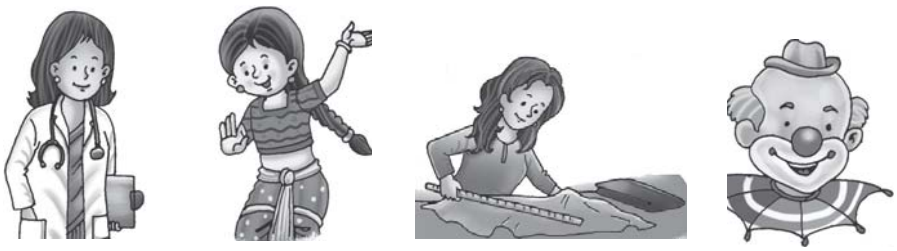

Name them: **4**

3.

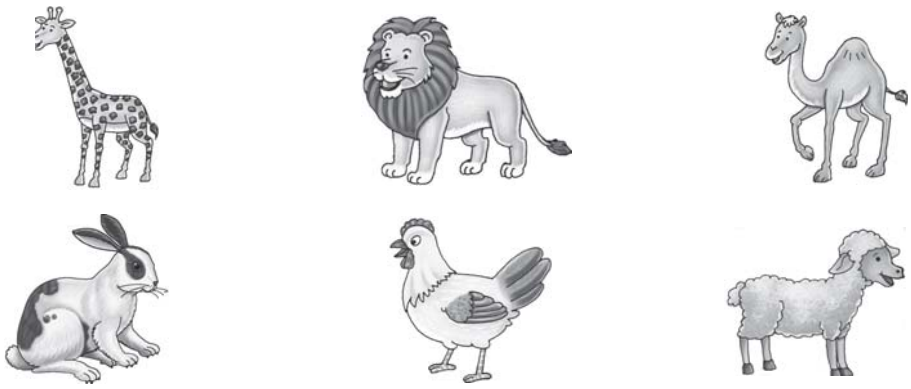

Look at each picture. Name them. Also say whether they are wild or domestic: **6**

4. Name them: **5**

a. Any one bird. .....

b. Animal that gives us milk. .....

c. A pet animal. .....

d. One who drives a vehicle. .....

e. Name of an actor. .....

5.

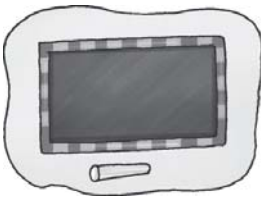

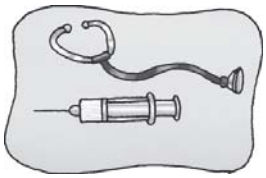

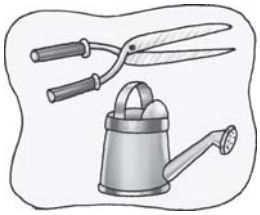

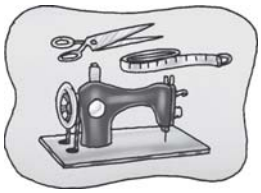

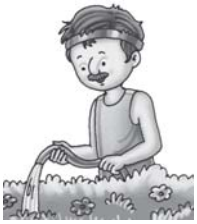

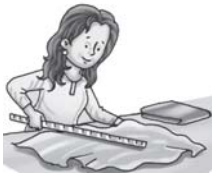

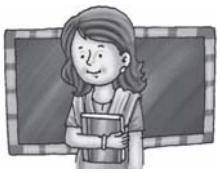

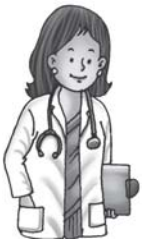

Draw line to match: **4**

(Model Question Paper)

ANNUAL EXAMINATION

LKG

Total Marks Obtained out of 25

Time : 2 hrs
Max. Marks : 25

Our Little World - English

(Oral Examination)

1. Say the letters of the alphabet from A to Z: 3

2. Loot at each picture and fill in which a, e, i, o, or u: 3

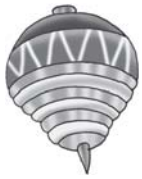

t ..... p

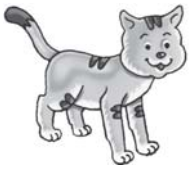

c ..... t

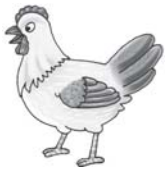

h ..... n

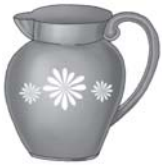

j ..... g

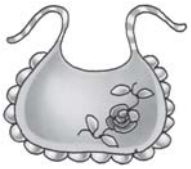

b ..... b

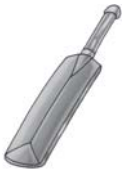

b ..... t

3. One picture does not belong to the group. Which one is that? 4

a.

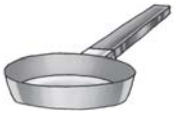

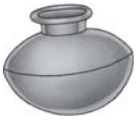

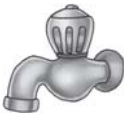

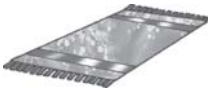

'a' sounding words :

b.

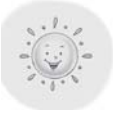

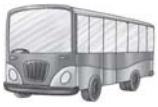

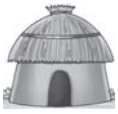

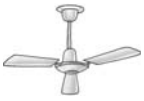

'u' sounding words :

4. Match capital letter to small letter: **4**

R	z
Q	k
K	r
Z	q

5. Tick two pictures for each letter: **8**

V →

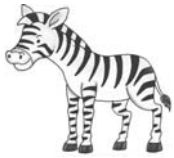
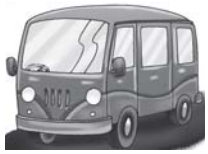
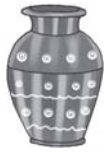

W →

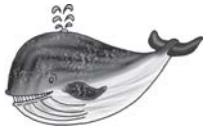
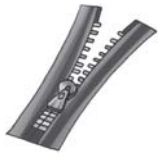
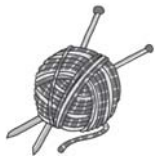

Y →

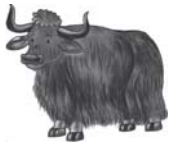
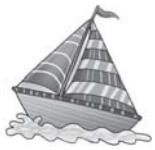
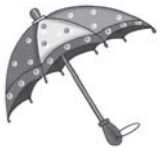

X →

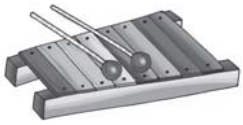
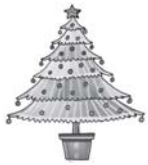
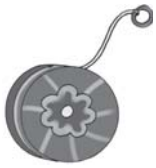

6. Recite a nursery rhyme you have learnt: **3**

(Model Question Paper)

ANNUAL EXAMINATION
LKG

Time : 2 hrs
Max. Marks : 25

Total Marks Obtained out of 25

Our Little World - Mathematics

(Oral Examination)

1.

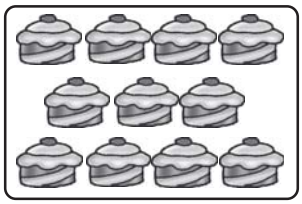

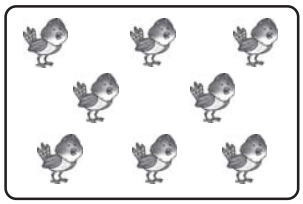

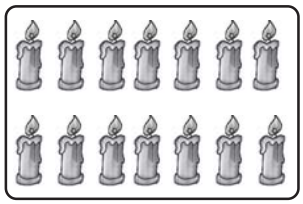

Count and circle the correct number: **6**

11 12 13	7 8 9	12 13 14

2.

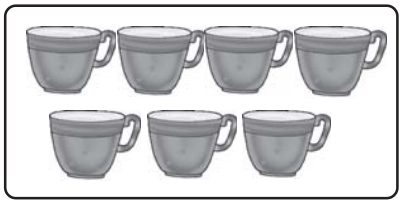

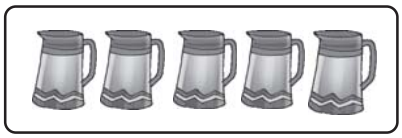

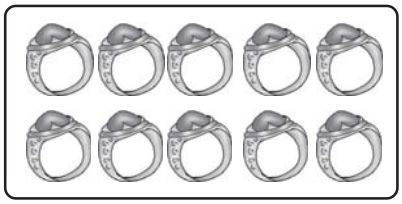

Match to correct number and number name: **6**

10	seven
7	five
5	ten

3. Say the missing numbers: **2**

1		3	4		6		8		10
11	12		14			17		19	20

4. a.

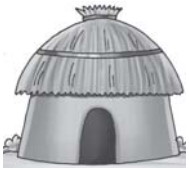

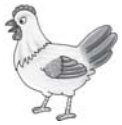

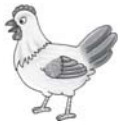

Tick the hen that is near the hut: **6**

b.

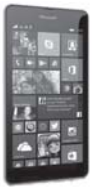

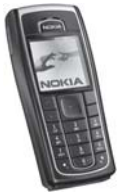

Tick the thick object:

c.

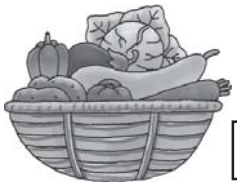

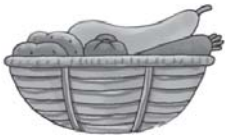

Which is less?

5.

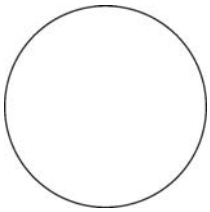

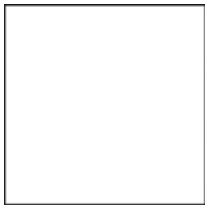

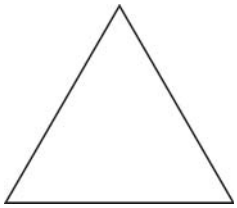

Tick the name: **3**

circle ☐ triangle ☐ rectangle ☐

square ☐ square ☐ triangle ☐

6.

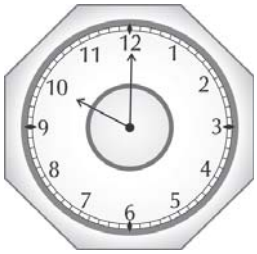

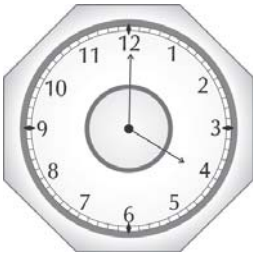

What is the time? **2**

(Model Question Paper)

ANNUAL EXAMINATION
LKG

Total Marks Obtained out of 25 ☐

Our Little World - EVS

(Oral Examination)

Time : 2 hrs
Max. Marks : 25

1.

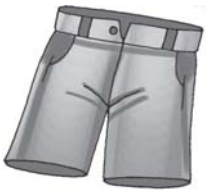

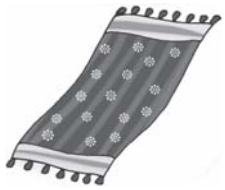

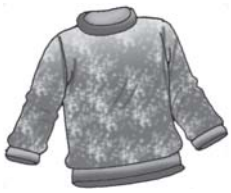

Tick the name: **6**

shorts ☐ frock ☐ sweater ☐

shirt ☐ shawl ☐ saree ☐

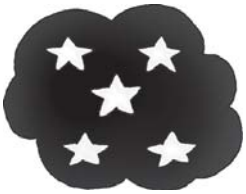

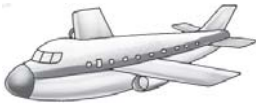

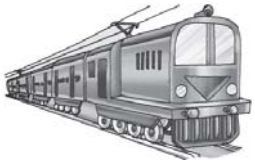

stars ☐ aeroplane ☐ tractor ☐

moon ☐ bullock cart ☐ train ☐

2. a.

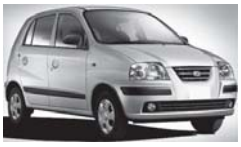

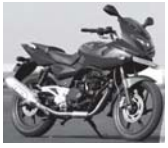

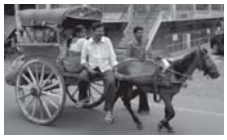

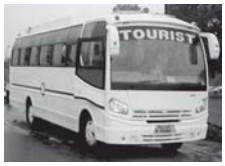

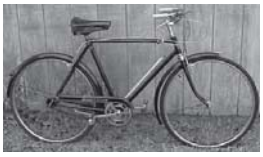

Look at each vehicle and say its name.

b. Do they move at slow or fast speed? **10**

3.

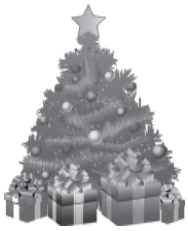

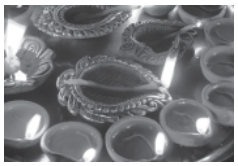

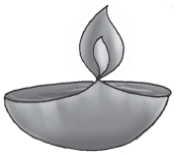

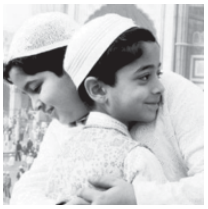

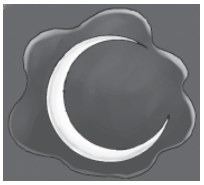

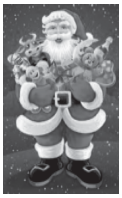

Match to festival: **3**

4.

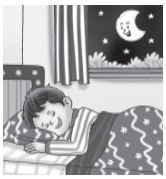

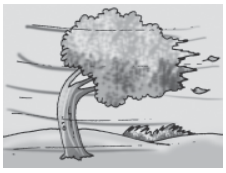

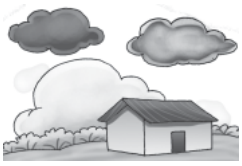

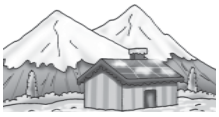

Tick the correct option: **4**

day	☐	rainy day	☐	hot day	☐	cold day	☐
night	☐	windy day	☐	cloudy day	☐	hot day	☐

5. Answer in a word: **2**

a. How do you wish others in the morning?

.....

b. How do you wish others at night?

.....